Name : _____ Score : _____

Teacher : _____ Date : _____

Answer the Questions Based on the Venn Diagram

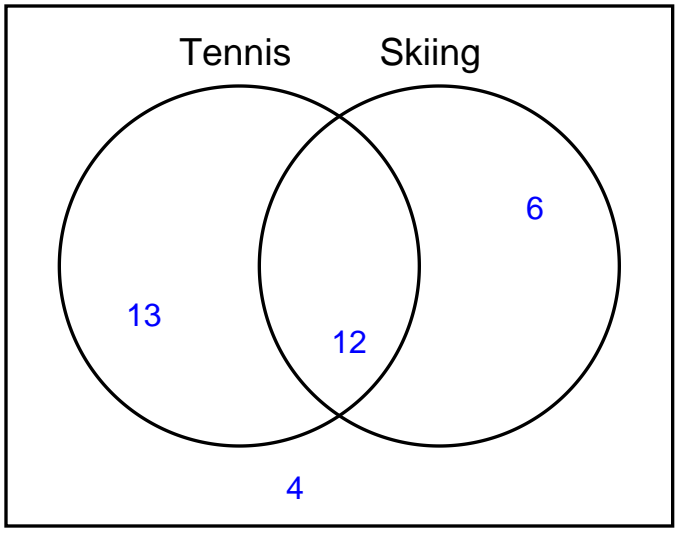

1) How many students like both Tennis and Skiing ? _____

2) How many students do not like Skiing ? _____

3) How many students do not like Tennis ? _____

4) How many students do not like both Tennis and Skiing ? _____

5) How many students like Skiing ? _____

6) How many students only like Skiing ? _____

7) How many students like Tennis ? _____

8) How many students do not like either Tennis or Skiing ? _____

9) How many students only like Tennis ? _____

10) How many students like Tennis or Skiing ? _____

Math-Aids.Com
Venn Diagrams

Name : _____ Score : _____

Teacher : _____ Date : _____

Answer the Questions Based on the Venn Diagram

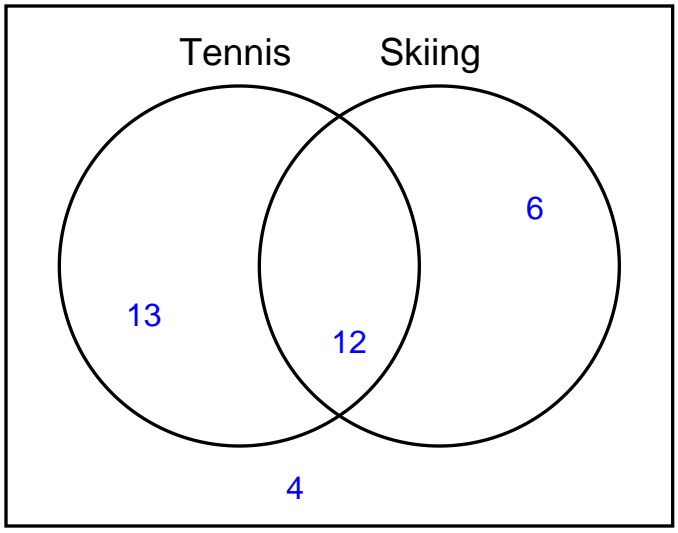

1) How many students like both Tennis and Skiing ? 12

2) How many students do not like Skiing ? 17

3) How many students do not like Tennis ? 10

4) How many students do not like both Tennis and Skiing ? 23

5) How many students like Skiing ? 18

6) How many students only like Skiing ? 6

7) How many students like Tennis ? 25

8) How many students do not like either Tennis or Skiing ? 4

9) How many students only like Tennis ? 13

10) How many students like Tennis or Skiing ? 31

Math-Aids.Com
Venn Diagrams